19.1.21

Doubles

LO: To find the double of a given number.

Task: First complete the ladybirds by adding double the amount of spots then use these answers to help you complete part 2 by adding 1 more.

Part 1.

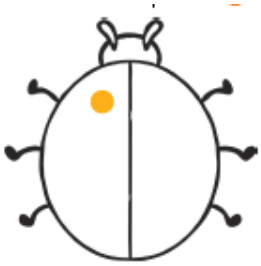

Double 1 is _____

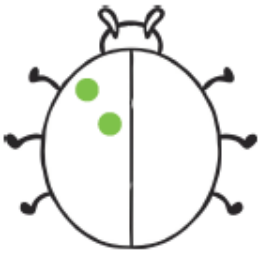

Double 2 is _____

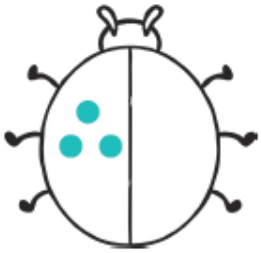

Double 3 is _____

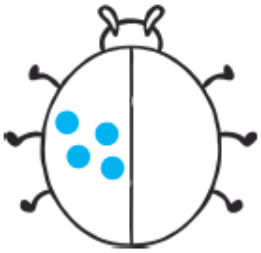

Double 4 is _____

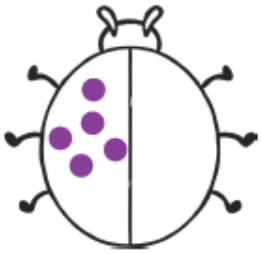

Double 5 is _____

Part 2.

2 + 2 + 1 = _____

3 + 3 + 1 = _____

4 + 4 + 1 = _____